SA Exam Papers | This paper was downloaded from saexampapers.co.za

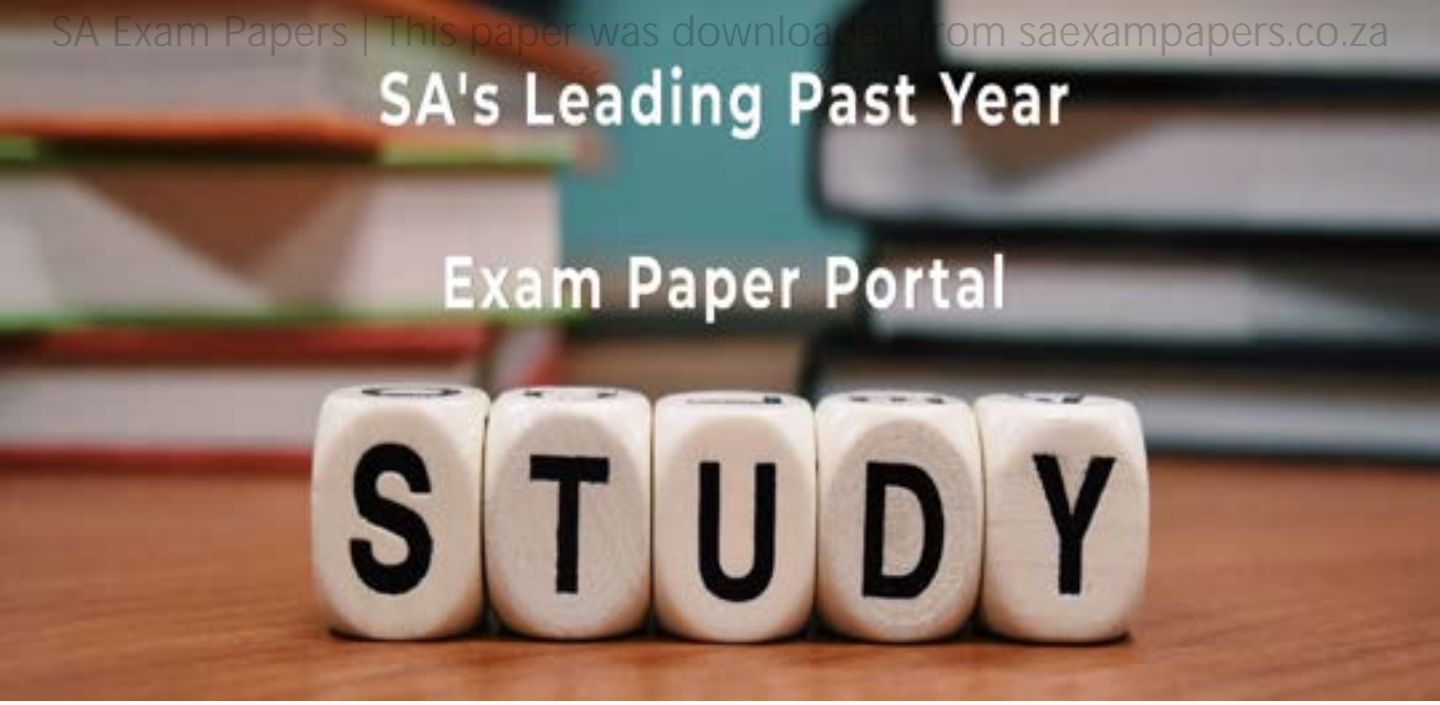

You have Downloaded, yet Another Great Resource to assist you with your Studies ☺

Thank You for Supporting SA Exam Papers

Your Leading Past Year Exam Paper Resource Portal

Visit us @ www.saexampapers.co.za

SA EXAM PAPERS

SA Exam Papers | This paper was downloaded from saexampapers.co.za

basic education

Department:
Basic Education
REPUBLIC OF SOUTH AFRICA

SENIOR CERTIFICATE EXAMINATIONS/ NATIONAL SENIOR CERTIFICATE EXAMINATIONS

MATHEMATICAL LITERACY P2

ADDENDUM

2023

This addendum consists of 4 pages with 3 annexures.

Copyright reserved

SA EXAM PAPERS

ANNEXURE A

QUESTION 1.2

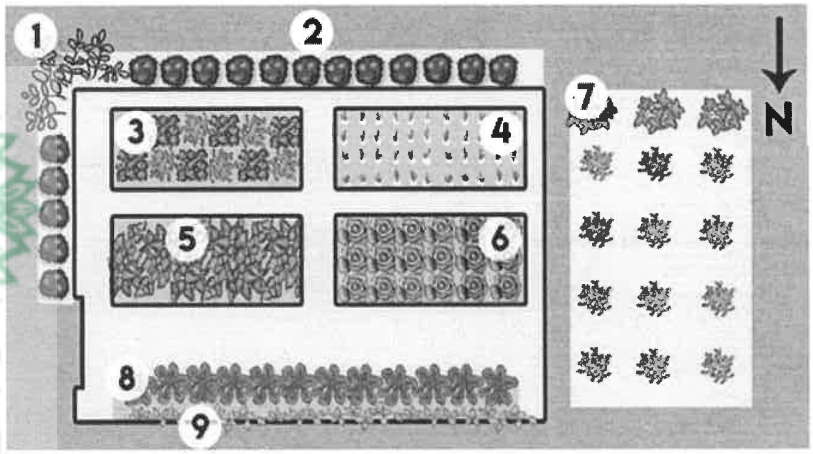

LAYOUT OF A VEGETABLE GARDEN WITH DIFFERENT PLANT BEDS

Plant bed number	Plant type
1	Sage
2	Marigold
3	Tomatoes/Rocket and other greens
4	Onions
5	Potatoes
6	Cabbages
7	Okra/Tomatoes
8	Kale
9	Peas

TABLE 2: PLANTS WITH THEIR PARTNER PLANTS[1]

PLANT	PARTNER PLANTS					
Lettuce	Mint	Chives	Dill	Beans	Beetroot	Onions
Potatoes	Corn	Cabbage	Peas	Squash	Beans	
Onions	Carrots	Parsnip	Lettuce	Cabbage	Beetroot	Tomatoes
Squash	Corn	Peas	Radish	Dill	Beans	
Cucumber	Corn	Cabbage	Beans	Radish	Celery	Lettuce

[1]Partner plants are plants that grow well when planted next to each other.

SA EXAM PAPERS
SA Exam Papers | This paper was downloaded from saexampapers.co.za

SA Exam Papers | This paper was downloaded from saexampapers.co.za

ANNEXURE B

QUESTION 2.1

ITEM LIST

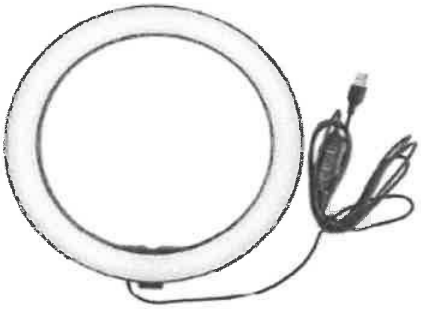

Ring light

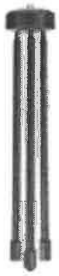

Tripod

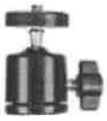

Pan-tilt

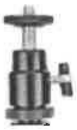

Pan-tilt

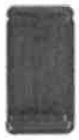

Cellphone holder

ASSEMBLY INSTRUCTIONS

A 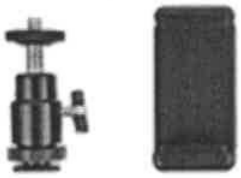 Prepare the pan-tilt and the cellphone holder.	**B** 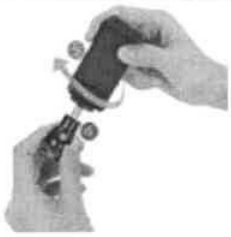 Install the cellphone holder on the pan-tilt. Tighten it, as shown, in the direction of the arrow.	**C** 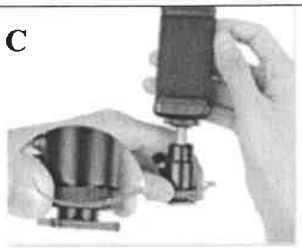 Loosen the bottom screw and leave a gap for easy installation on the ring light.
D 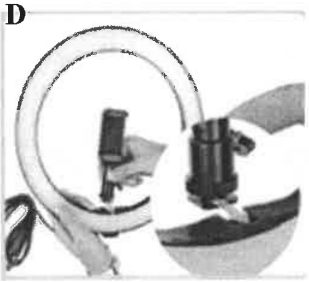 Mount the assembled cellphone holder on the ring of the ring light.	**E** 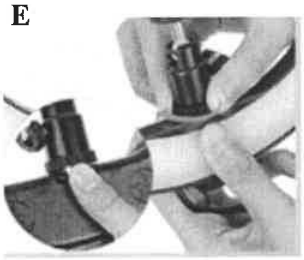 Press the clamp with your finger and rotate until tightened, as shown above.	**F** 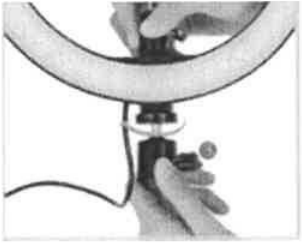 ?
G 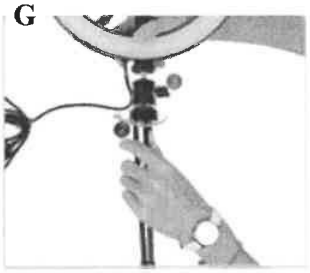 ?	**H** 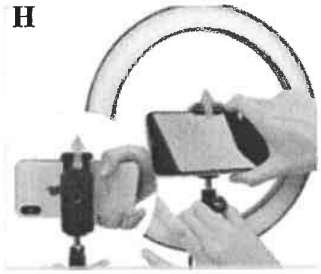 ?	**I** 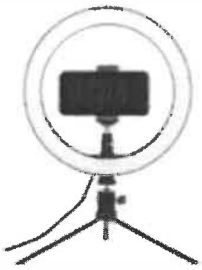 Completed assembly

SA EXAM PAPERS

SA Exam Papers | This paper was downloaded from saexampapers.co.za

ANNEXURE C

QUESTION 5

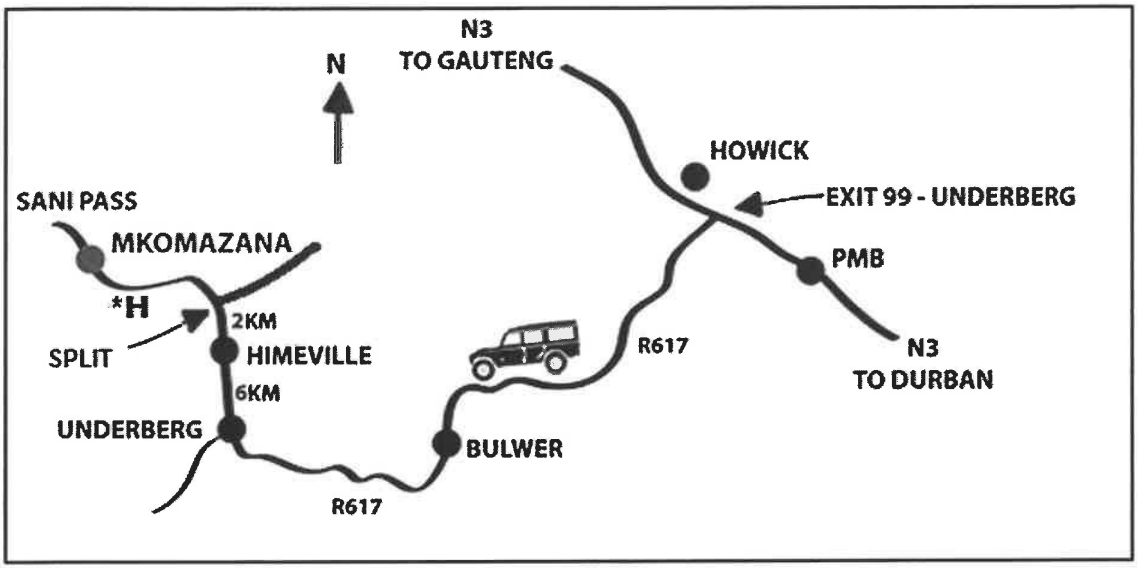

ROUTE MAP TO MKOMAZANA

[Source: mkomazana.co.za]

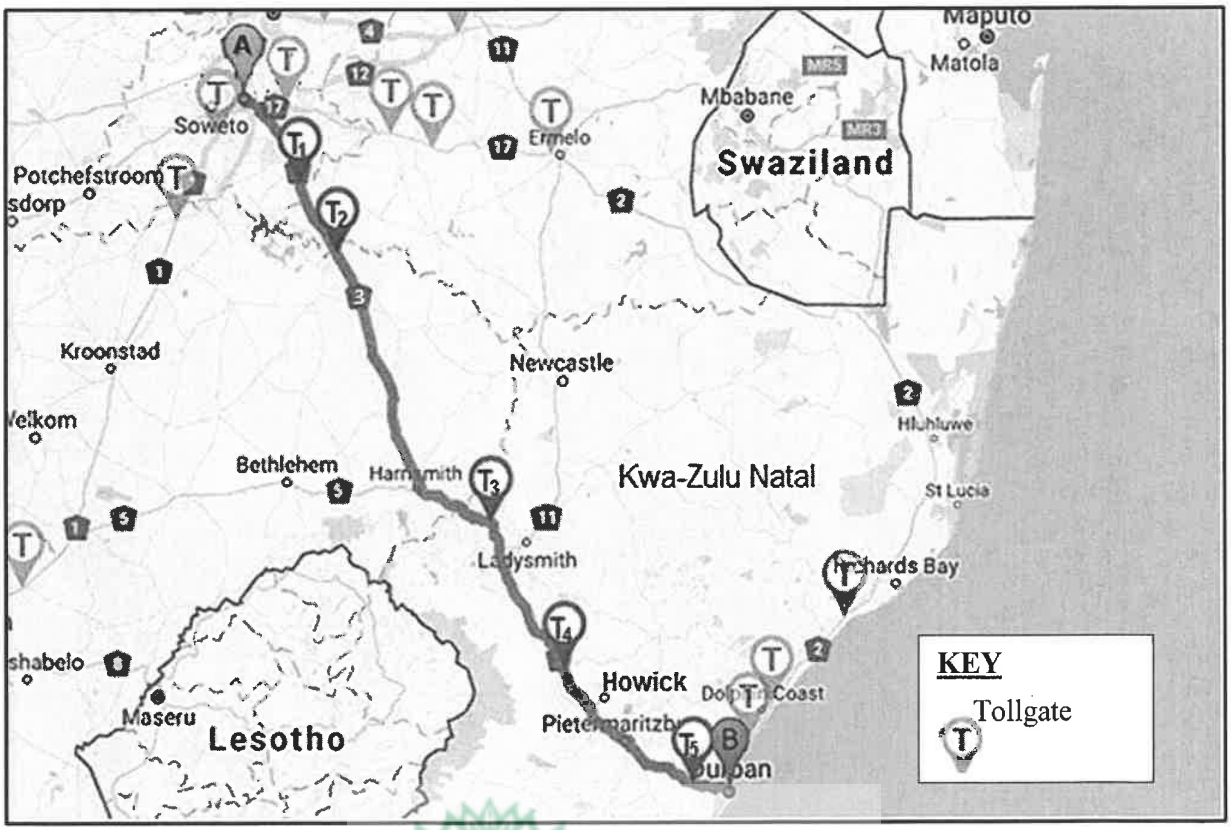

ROUTE MAP FROM JOHANNESBURG (A) TO DURBAN (B)

Copyright reserved

SA EXAM PAPERS